Name _____ Period _____

Graphing by Hand

1)

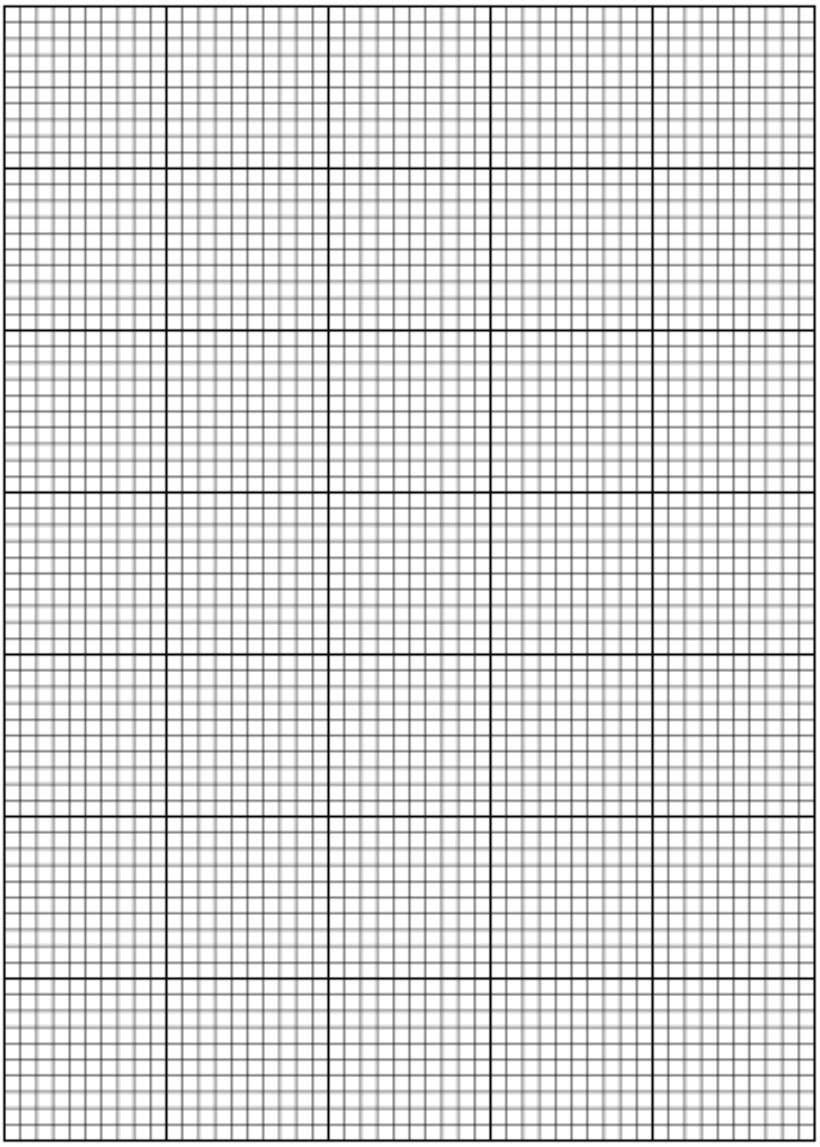

Let's try an example that will make you think hard about the scale to use.

x values	y values
0	0
2	13
4	26
6	39
8	52
10	65

2)

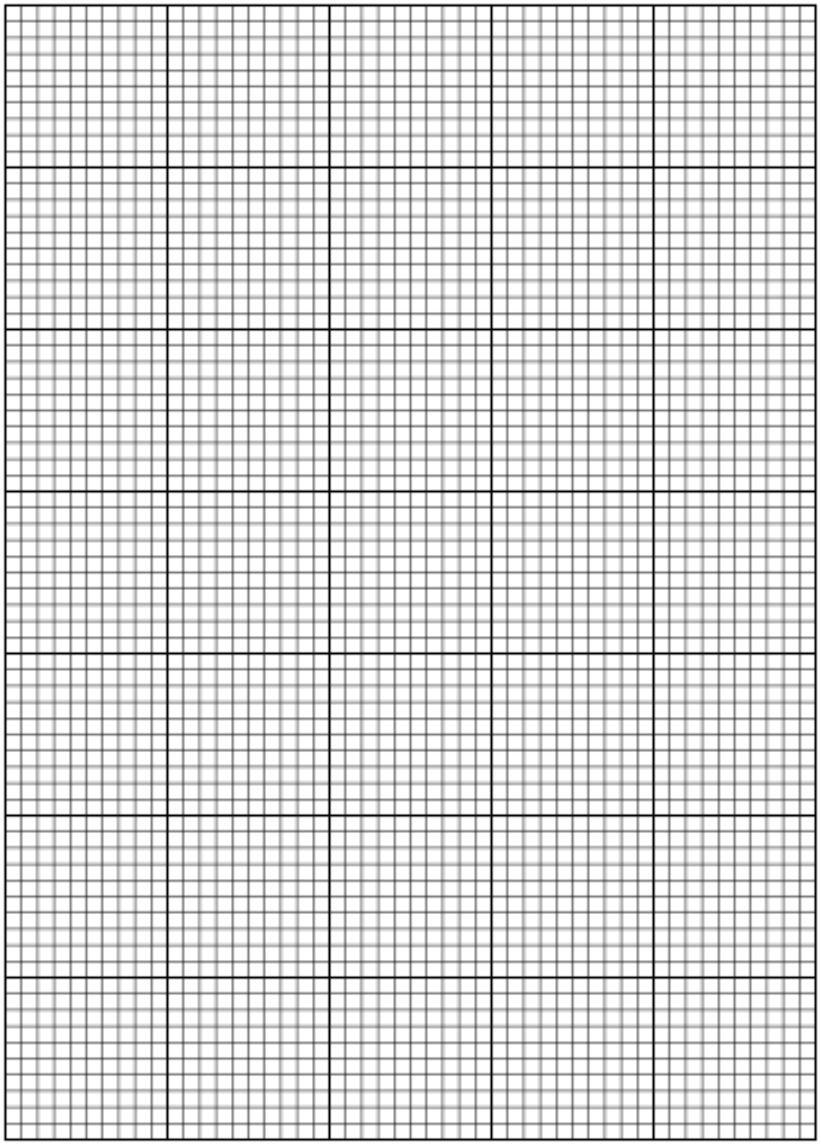

Another example with a more complicated scale to use.

x values	y values
0	1
1	2.33
2	3.66
3	4.99
4	6.32

3)

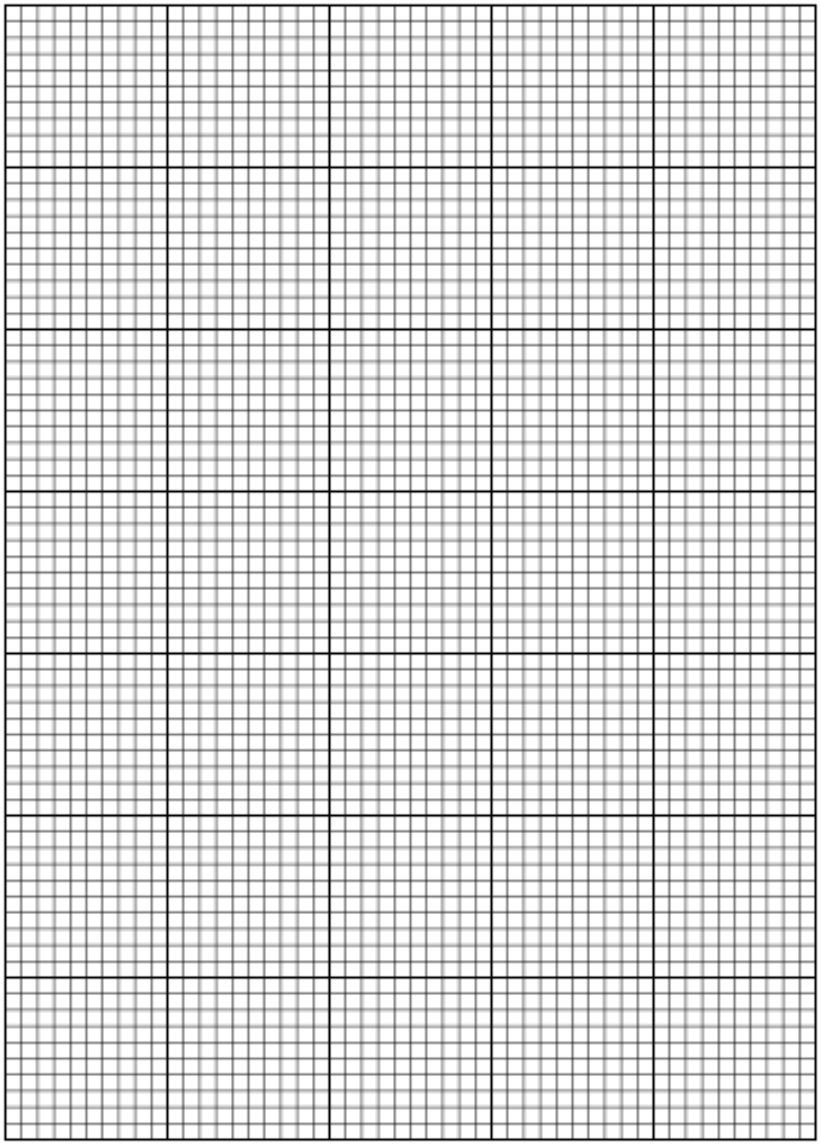

Now let's try a data set that has some negative numbers.

x values	y values
0	-5
1	-3
2	-1
3	1
5	5

4)

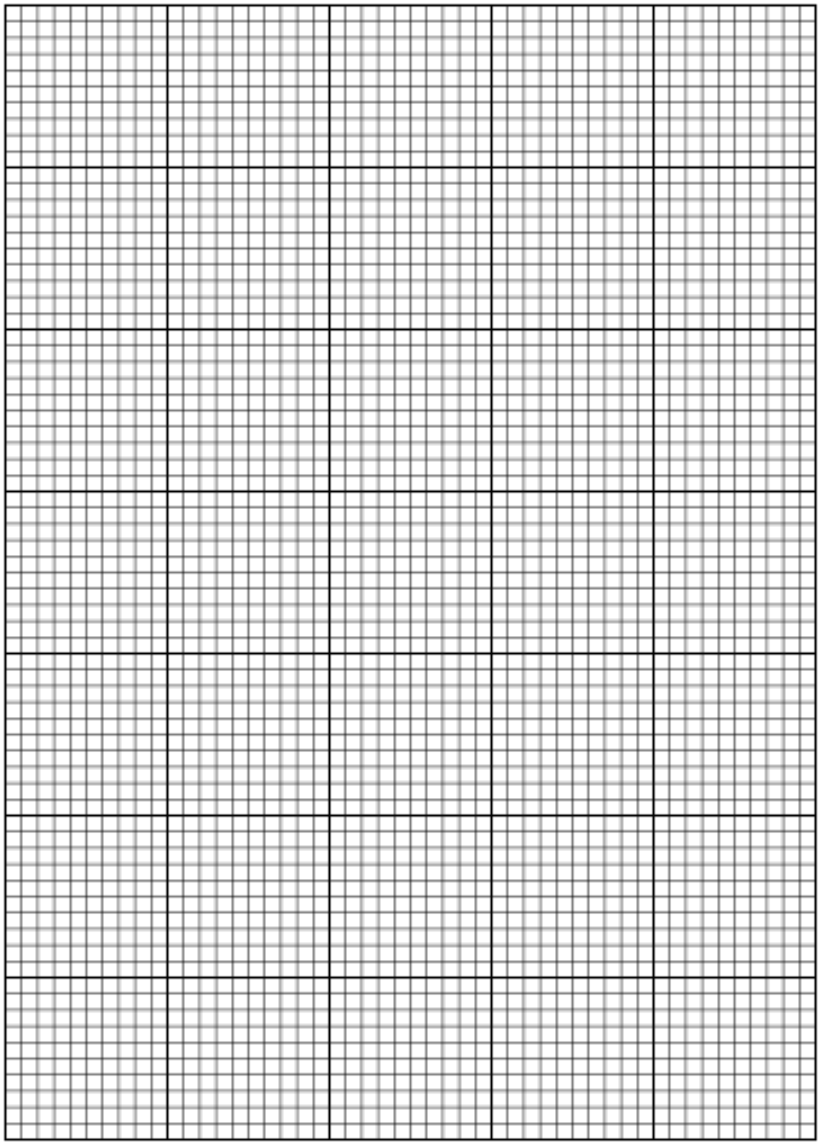

Now try something that is not a straight line.

x values	y values
2	60
3	40
4	30
8	15
10	12